Name: Date: Hour:

Area Review (pg 344)

Find the area of each figure.

1.

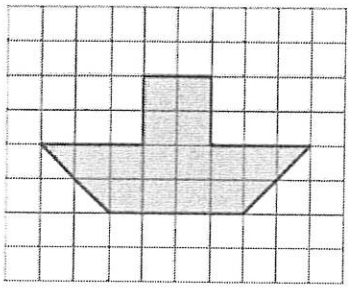

2.

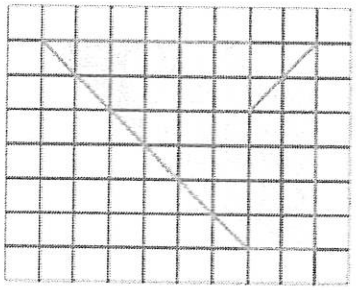

3.

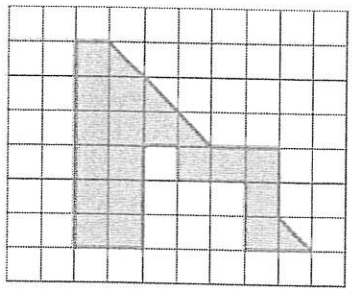

Find the area of the circles.

4.

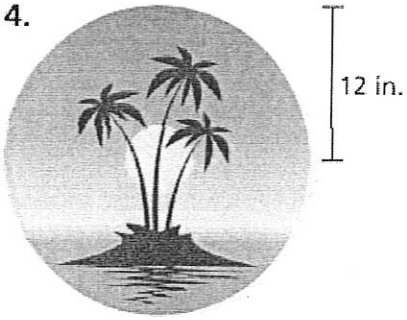

5.

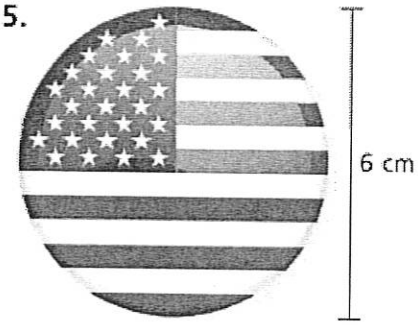

6.

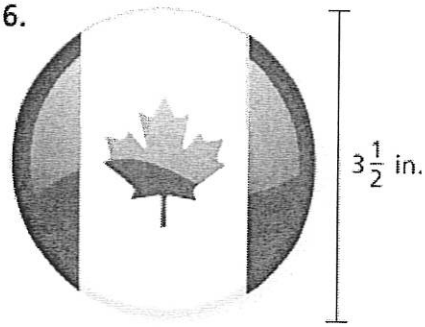

Find the area of each composite figure.

7.

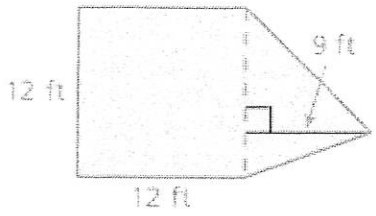

8.

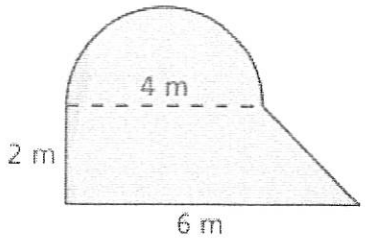

9.

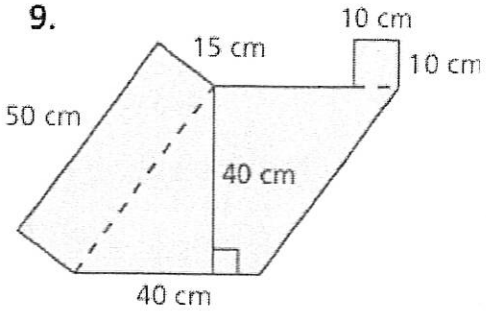

10.

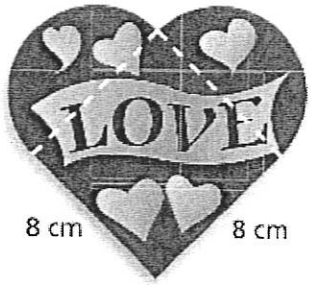

The heart-shaped card is made up of a square and two semicircles. Find the area.

11.

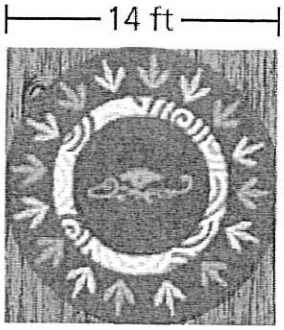

The circular rug is placed on a square floor. The rug touches all four walls. How much of the floor space is not covered by the rug?

12. A desk is shaped like a semicircle with a diameter of 28 inches. What is the area?