Name_____date_____hr_____

Mixed Review: Surface Area and Volume of Solids

Find the Surface Area of the following solids. Round all answers to the nearest tenth when possible.

1.

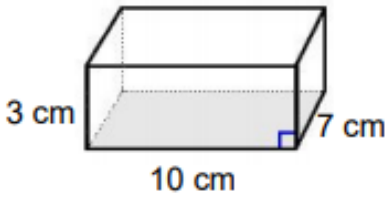

2.

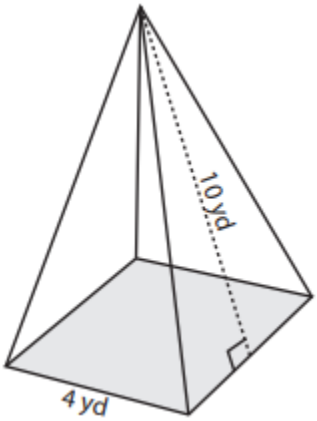

3.

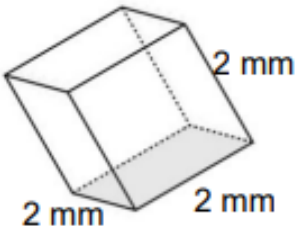

4.

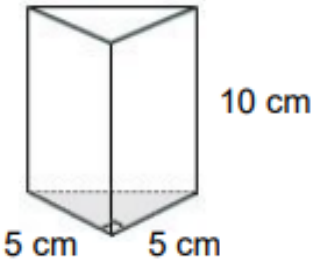

Find the Volume of the following solids. Round all answers to the nearest tenth when possible.

5.

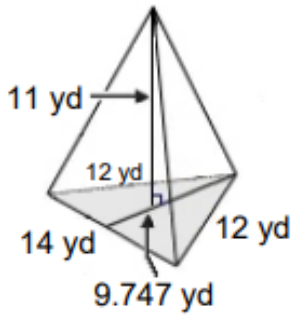

6.

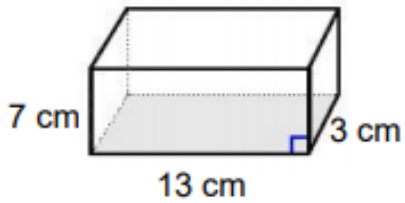

7.

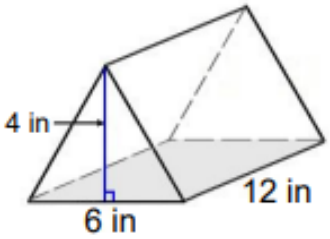

8.

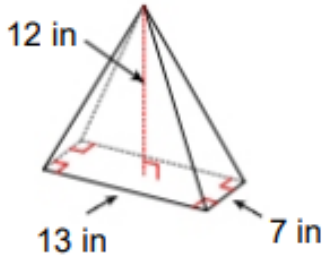