Surface Area-Mixed Shapes

Find the exact surface area of each shape.

1)

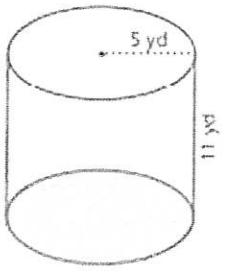

Surface Area = _____

2)

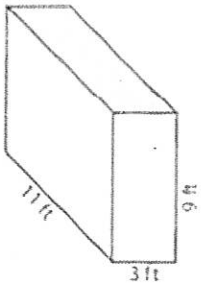

Surface Area = _____

3)

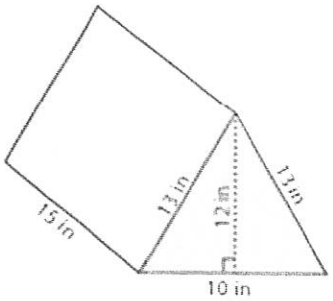

Surface Area = _____

4)

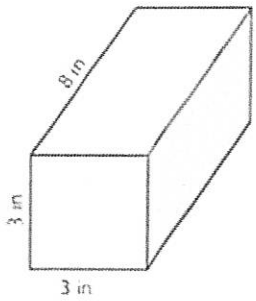

Surface Area = _____

5)

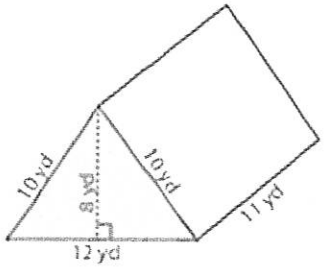

Surface Area = _____

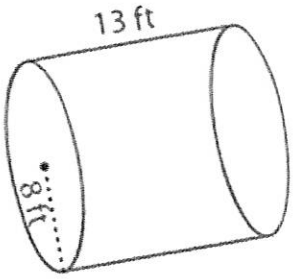

Surface Area = _____

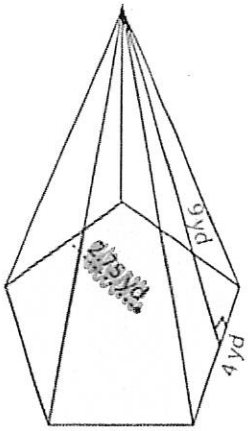

$A_{\square} = 50.5 yd^2$

Surface Area = _____

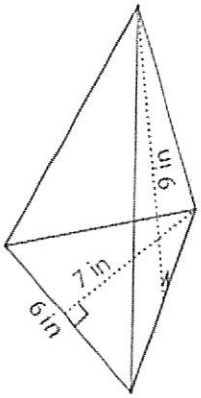

Surface Area = _____

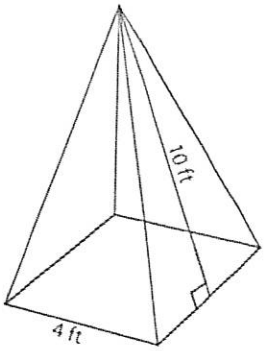

Surface Area = _____

Name : _____ Score : _____

Volume - Mixed Shapes

ES1

Find the exact volume of each shape.

1)

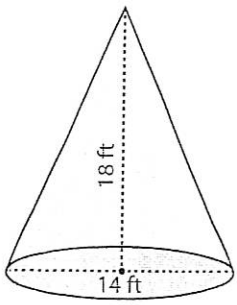

Volume = _____

2)

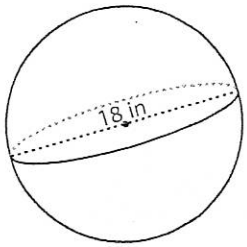

Volume = _____

3)

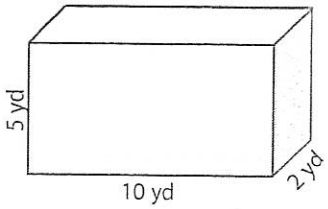

Volume = _____

4)

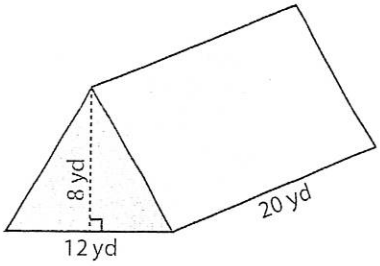

Volume = _____

5)

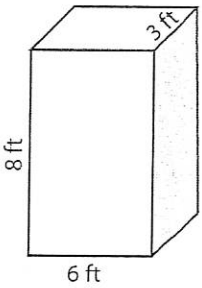

Volume = _____

6)

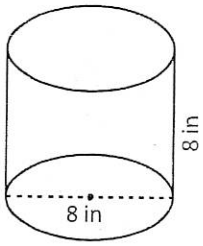

Volume = _____

7)

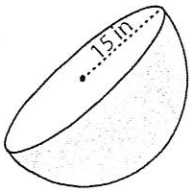

Volume = _____

8)

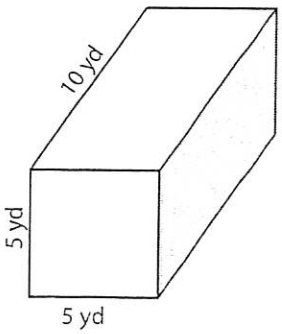

Volume = _____

9)

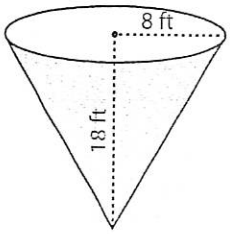

Volume = _____